Warm Up 6: Hydrosphere
9-28-18

LT I can describe the hydrosphere and explain why it rains so much between the coast and bend

Q1. What "sphere" is all the water located in?

Q2. The hydrosphere is part of what other "spheres"?

Warm Up 6: Hydrosphere
9-28-18

LT I can describe the hydrosphere and explain why it rains so much between the coast and bend

Q1. What "sphere" is all the water located in?
A1. Hydrosphere

Q2. The hydrosphere is part of what other "spheres"?
A2. The atmosphere and Lithosphere

Review: HW 3 Lithoshpere

You will spend 1 minute with each of your partners comparing and contrasting your answers.

I want you to write down 1 of your biggest discrepancies with each partner to share with the class.

Today's Plan

Warm Up	10 min
Correct HW 3	5 min
Reading HW 7	20 min
Lecture	10 min

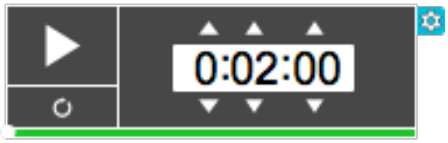

HW 7: Hydrosphere

Read the packet and answer the worksheet.

If you finsh work on:

HW5: Study Guide

HW6: Note Card

Quiz tomorrow / NO HW packet

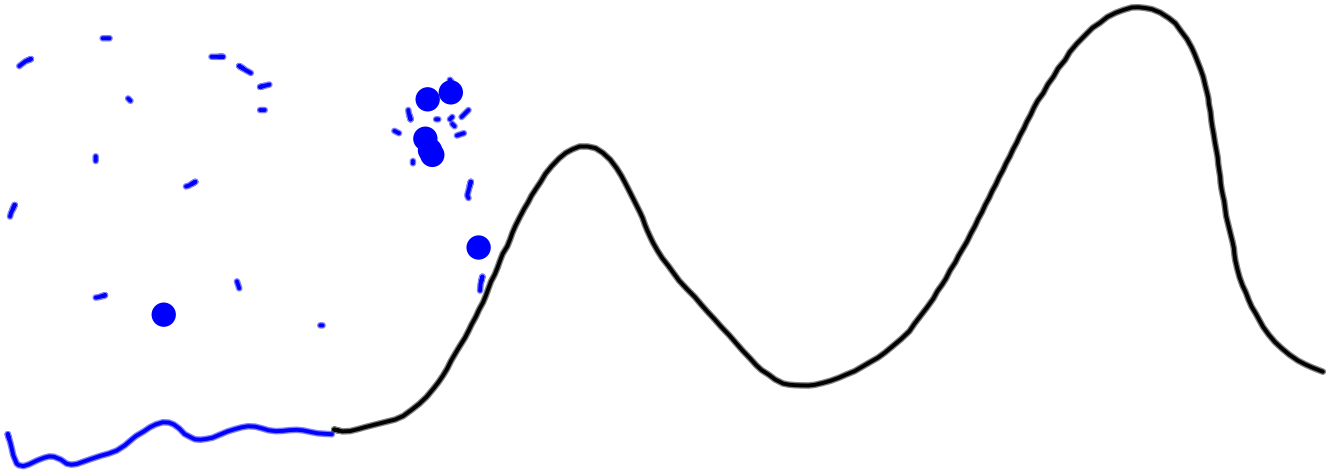

What is a cloud?

What is evaporation / condensation?

The Water Cycle: Hydrosphere

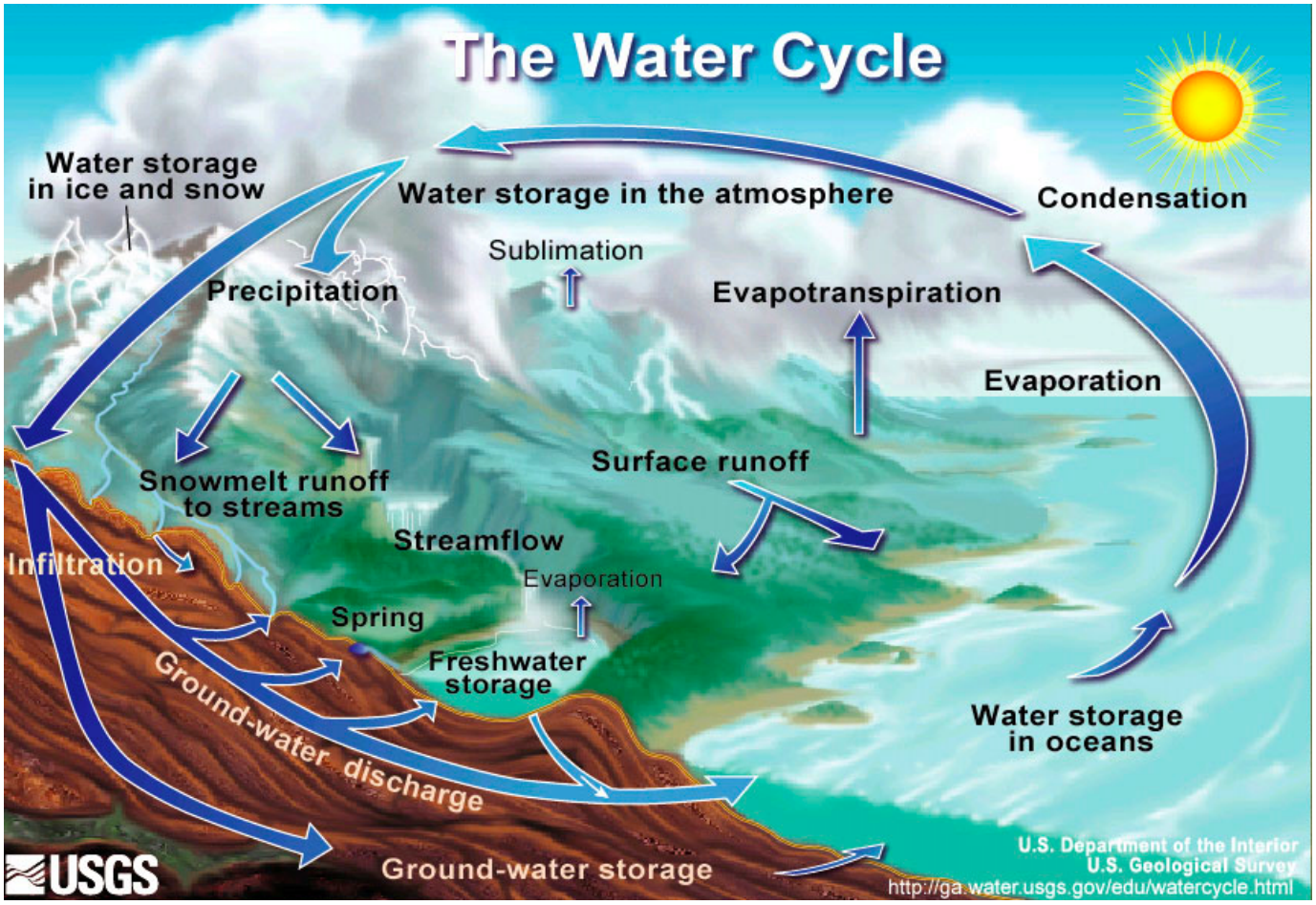

The Oregon Coast Range

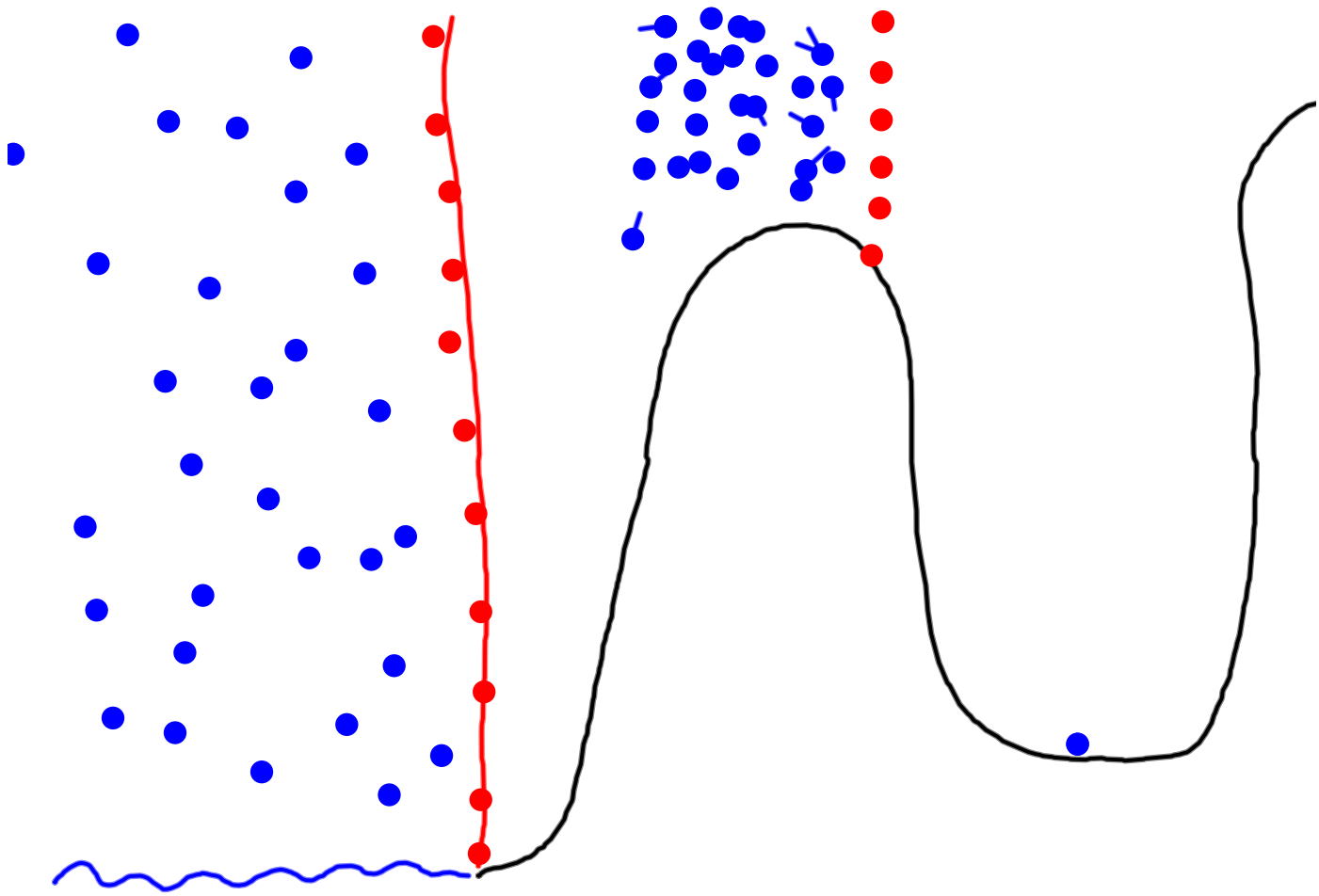

What is the temp at higher altitudes in the atmosphere?

What is the volume to hold water vapor on cost versus mountain range?

What would happen to water vapor as it hits the mountain range?

5 minutes to discus.

Warm Up 6: Hydrosphere
9-28-18

LT I can describe the hydrosphere and explain why it rains so much between the coast and bend

Q1. What "sphere" is all the water located in?

Q2. The hydrosphere is part of what other "spheres"?

Q3. What is the Hydrosphere

Q4. Why does it rain so much between the coast and Bend?

1

Warm Up 6: Hydrosphere
9-28-18

LT I can describe the hydrosphere and explain why it rains so much between the coast and bend

Q3. What is the Hydrosphere

A3. All the water on or near earths surface.

Q4. Why does it rain so much between the coast and Bend?

A4. As the water vapor is pushed up by the mountain range it's pressure goes up and is pushed into colder temp resulting in condensation and rain fall.